Please write clearly in block capitals.

Centre number | | | | | | Candidate number | | | | |

Surname _____

Forename(s) _____

Candidate signature _____

I declare this is my own work.

Level 2 Certificate
FURTHER MATHEMATICS

Paper 2 Calculator

Time allowed: 1 hour 45 minutes

Materials

For this paper you must have:
- a calculator
- mathematical instruments.

Instructions
- Use black ink or black ball-point pen. Draw diagrams in pencil.
- Fill in the boxes at the top of this page.
- Answer **all** questions.
- You must answer the questions in the spaces provided. Do not write outside the box around each page or on blank pages.
- If you need extra space for your answer(s), use the lined pages at the end of this book. Write the question number against your answer(s).
- Do all rough work in this book. Cross through any work you do not want to be marked.
- In all calculations, show clearly how you work out your answer.

Information
- The marks for questions are shown in brackets.
- The maximum mark for this paper is 80.
- You may ask for more graph paper and tracing paper. These must be tagged securely to this answer book.
- The use of a calculator is expected but calculators with a facility for symbolic algebra must **not** be used.

For Examiner's Use	
Pages	Mark
2–3	
4–5	
6–7	
8–9	
10–11	
12–13	
14–15	
16–17	
18–19	
TOTAL	

Do not write outside the box

Answer **all** questions in the spaces provided.

1 Expand and simplify $5(2x - 1) + 4(11 - x)$

Give your answer in the form $a(bx + c)$ where a, b and c are integers greater than 1

[3 marks]

Answer _____

2 (a) $5m$ is decreased by 40%

The answer is $(m + 1)$

Work out the value of m.

[2 marks]

Answer _____

Do not write outside the box

2 (b) Solve $\sqrt[3]{2w-10} = 18$

[2 marks]

$w =$ _____

3

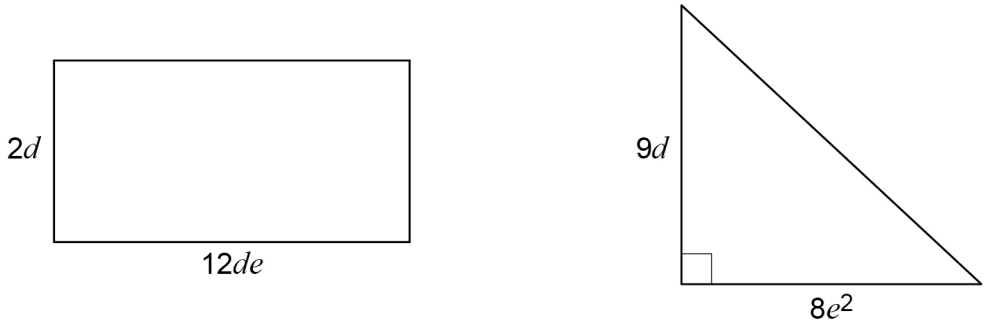

The rectangle and triangle shown have equal areas.

Not drawn accurately

Work out the value of $\frac{d}{e}$

Give your answer in its simplest form.

[3 marks]

Answer _____

10

Turn over ►

Do not write outside the box

4

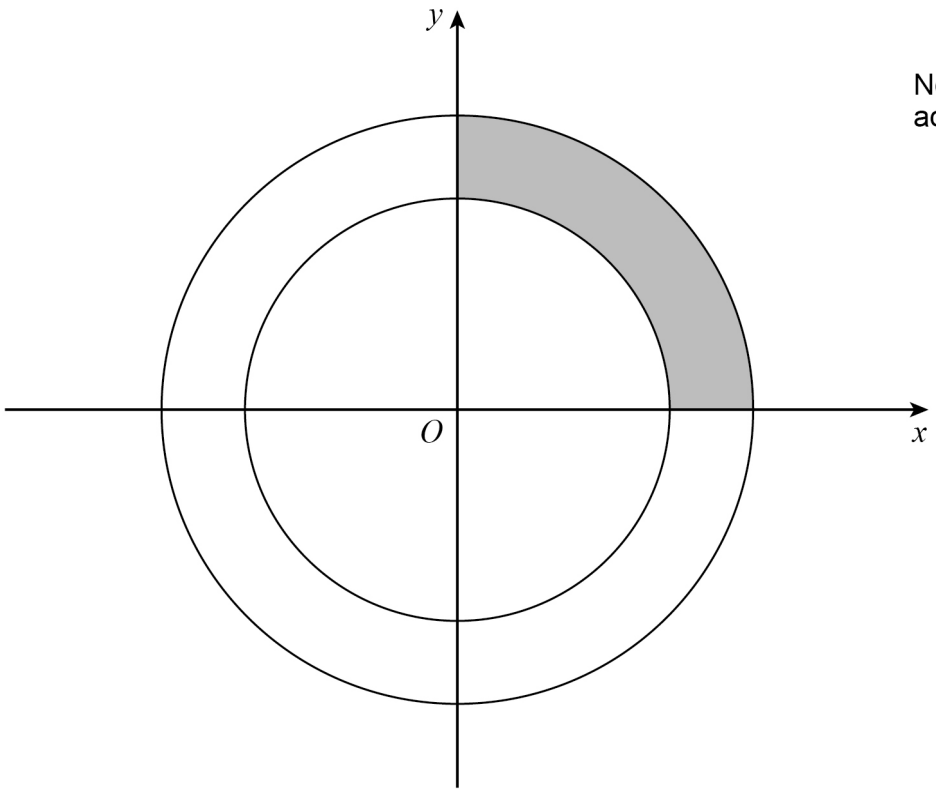

The equations of the two circles shown are

$$x^2 + y^2 = 100 \quad \text{and} \quad x^2 + y^2 = 36$$

Not drawn accurately

Work out the shaded area.

Give your answer as an integer multiple of π.

[3 marks]

Answer _____ units^2

Do not write outside the box

5

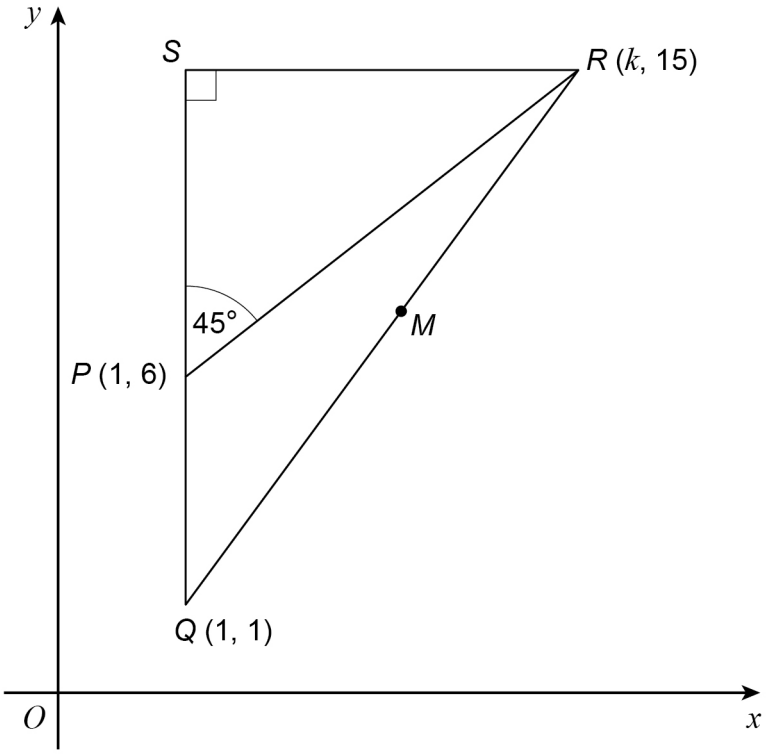

SQR is a right-angled triangle.

P is a point on *SQ*.

Angle *SPR* = 45°

M is the midpoint of *QR*.

k is a constant.

Not drawn accurately

Work out the coordinates of *M*.

[3 marks]

Answer (_____ , _____)

6

Turn over ►

Do not write outside the box

6 Rearrange $y = \sqrt{\dfrac{x + 2w}{3}}$ to make w the subject.

[3 marks]

Answer _____

7 (a) a is a value greater than 1

Work out the value of m for which $(a^m)^4 = (a^5)^{2m}$

[2 marks]

$m =$ _____

7 (b) $w^3x^2y^5 = w^{13}x^7$

Write y in terms of w and x.

Give your answer in its simplest form.

[2 marks]

$y =$ _____

Do not write outside the box

8

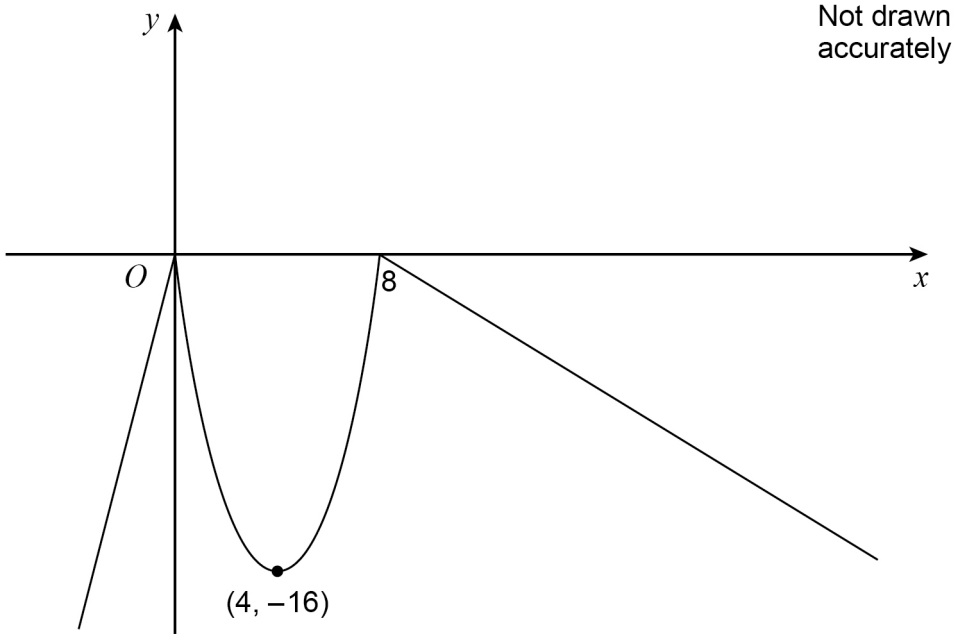

A function f is given by

$$\begin{aligned} f(x) &= 4x & x &< 0 \\ &= x^2 - 8x & 0 \leqslant x &\leqslant 8 \\ &= 16 - 2x & x &> 8 \end{aligned}$$

A sketch of $y = f(x)$ is shown.

Work out **all** the values of x for which $f(x) = -12$

[4 marks]

Answer _____

11

Turn over ►

Do not write outside the box

9 (a) Circle the expression that is equivalent to $\frac{1}{a}+\frac{1}{b}$

[1 mark]

$\frac{2}{a+b}$ $\frac{ab}{b+a}$ $\frac{2}{ab}$ $\frac{b+a}{ab}$

9 (b) Simplify fully $\frac{6c^4-c^3}{36c^2-1}$

[3 marks]

Answer _____

Do not write outside the box

10 The radius of a sphere, in cm, is $\frac{3k}{2}$

The volume of the sphere, in cm^3, is 972π

Volume of a sphere $= \frac{4}{3}\pi r^3$ where r is the radius

Work out the value of k.

[3 marks]

Answer _____

11 Expand and simplify fully $(5x + 3y^2)(4x - y^2)$

[3 marks]

Answer _____

10

Turn over ►

Do not write outside the box

12

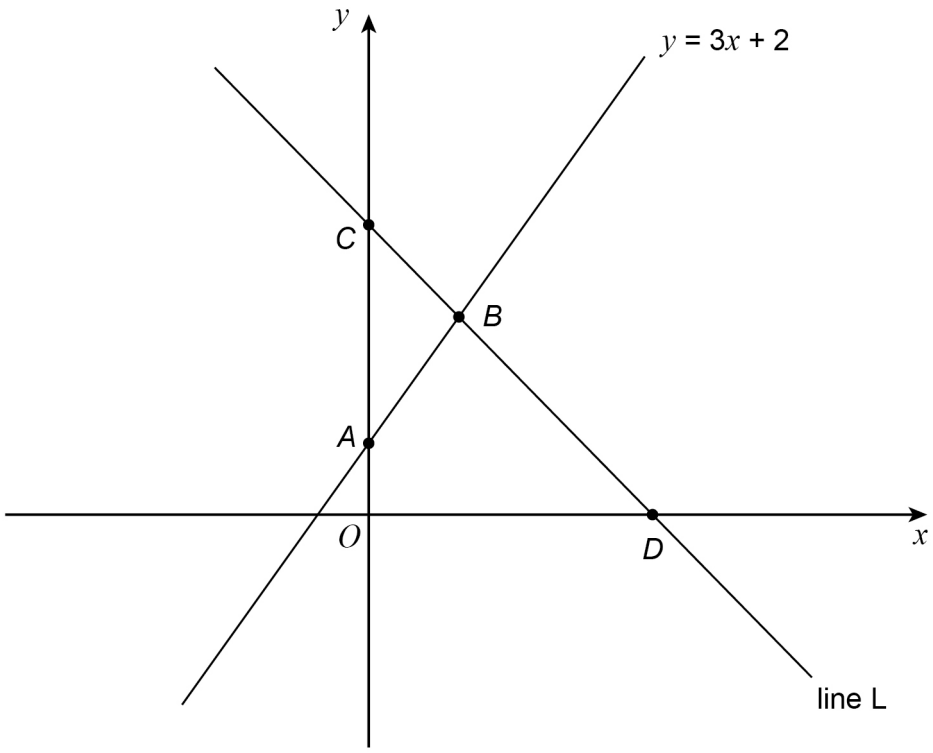

A and B are points on the line $y = 3x + 2$

B, C and D (5, 0) are points on the line L.

$OA : AC = 1 : 4$

Not drawn accurately

Work out the x-coordinate of B.

[5 marks]

Answer _____

Do not write outside the box

13 P is the point on the curve $y = ax^3 + 10x^2$ where $x = 2$

The gradient of the **normal** to the curve at P is $-\frac{1}{4}$

Work out the value of a.

[4 marks]

Answer _____

Turn over for the next question

9

Do not write outside the box

14 (a) $\mathbf{A} = \begin{pmatrix} 1 & 0 \\ 0 & -1 \end{pmatrix}$

Describe geometrically the single transformation represented by **A**.

[1 mark]

Answer _____

_____

14 (b) $\mathbf{B} = \begin{pmatrix} 0 & 1 \\ -1 & 0 \end{pmatrix}$

Describe geometrically the single transformation represented by $\mathbf{B}^2$

[2 marks]

Answer _____

_____

Do not write outside the box

15

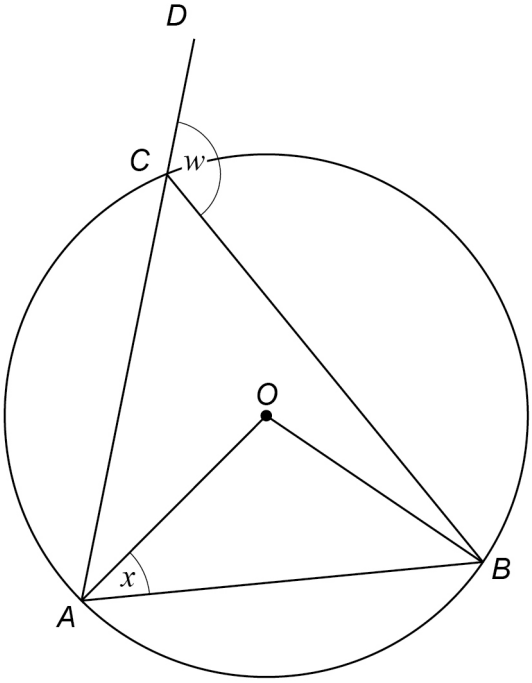

A, *B* and *C* are points on a circle, centre *O*.

ACD is a straight line.

Angle *BCD* = w

Not drawn accurately

Prove that $w = x + 90°$

[5 marks]

8

Turn over ►

Do not write outside the box

16 The coefficient of x^4 in the expansion of $(a + 2x)^6$ is 1500

Work out the **two** possible values of a.

[3 marks]

Answer _____ and _____

Do not write outside the box

17

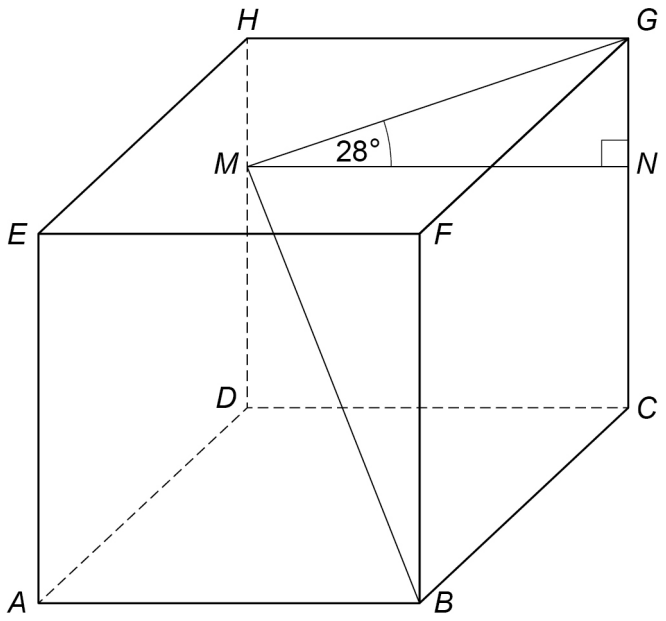

ABCDEFGH is a cube with side length 32 cm

M and *N* are points on *DH* and *CG* respectively.

Work out the size of the angle that the line *BM* makes with the plane *ABCD*.

[5 marks]

Answer _____ degrees

8

Turn over ►

Do not write outside the box

18 $y = 12x + \frac{3}{x}$

Show that y has a minimum value when $x = 0.5$

[5 marks]

Do not write outside the box

19 (a) $f(x) = (x + 2)^3$

g is a function such that $gf(x) = (x + 2)^{12}$

Work out an expression for $g(x)$

[1 mark]

Answer _____

19 (b) $h(x) = x^2 + 5$

k is a function such that $hk(x) = 4x^2 + 5$

Work out an expression for $kh(x)$

[2 marks]

Answer _____

Turn over for the next question

8

Do not write outside the box

20 Show that $\dfrac{2\sin x + \cos x}{\tan x} - \dfrac{1}{\sin x}$ can be written in the form $a\cos x + b\sin x$

where a and b are integers.

[4 marks]

Do not write outside the box

21 $3x^2 + 2bx + 8a$ can be written in the form $3(x + a)^2 + b + 2$

Work out the **two** possible pairs of values of a and b.

[6 marks]

$a =$ _____ $b =$ _____

$a =$ _____ $b =$ _____

END OF QUESTIONS

10

Do not write outside the box

There are no questions printed on this page

DO NOT WRITE ON THIS PAGE
ANSWER IN THE SPACES PROVIDED

Do not write outside the box

Question number	**Additional page, if required.** **Write the question numbers in the left-hand margin.**

Do not write outside the box

Question number	**Additional page, if required.** **Write the question numbers in the left-hand margin.**

Do not write outside the box

Question number	**Additional page, if required.** **Write the question numbers in the left-hand margin.**

Do not write outside the box

There are no questions printed on this page

DO NOT WRITE ON THIS PAGE
ANSWER IN THE SPACES PROVIDED

Copyright information

For confidentiality purposes, all acknowledgements of third-party copyright material are published in a separate booklet. This booklet is published after each live examination series and is available for free download from www.aqa.org.uk.

Permission to reproduce all copyright material has been applied for. In some cases, efforts to contact copyright-holders may have been unsuccessful and AQA will be happy to rectify any omissions of acknowledgements. If you have any queries please contact the Copyright Team.

Copyright © 2021 AQA and its licensors. All rights reserved.